Izračunaj.

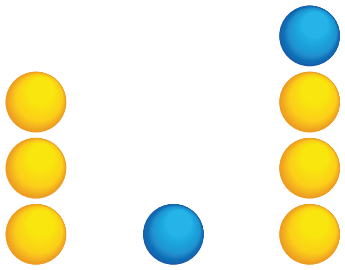

3 + 1 = ☐

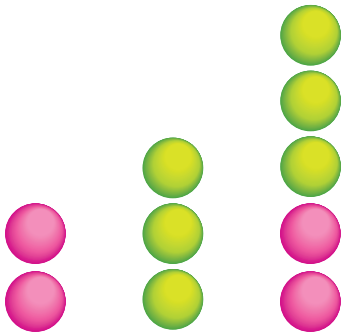

2 + 3 = ☐

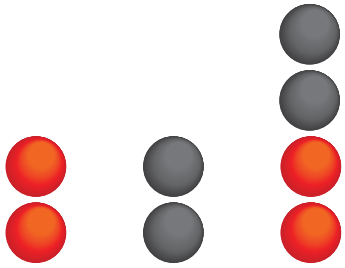

2 + 2 = ☐

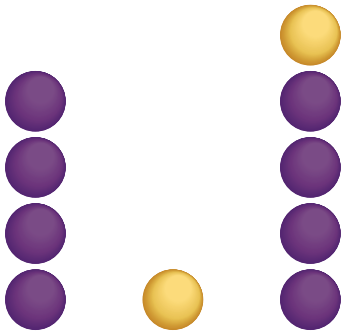

4 + 1 = ☐

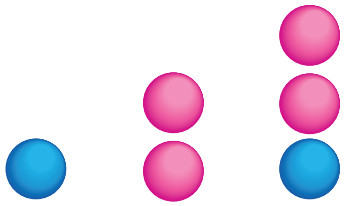

1 + 2 = ☐

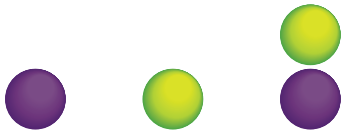

1 + 1 = ☐